Name:_____Date:_____

Measuring Dinosaurs by Height (Bar Graph)

paper clips

10							
9							
8							
7							
6							
5							
4							
3							
2							
1							
	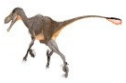	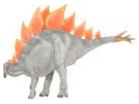	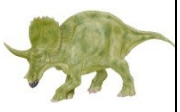	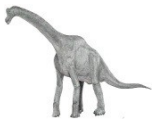	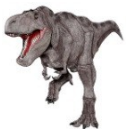	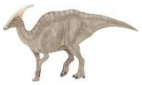	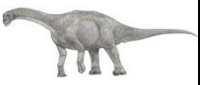

dinosaurs